WELLAND GOULDSMITH SCHOOL

CLASS-3

MATHEMATICS

Chapter-Time

Most clocks and watches have an hour hand and a minute hand.

1 minute is equal to 60 seconds. 1 hour is equal to 60 minutes.

24 hours is equal to 1 day.

Worksheet

1.

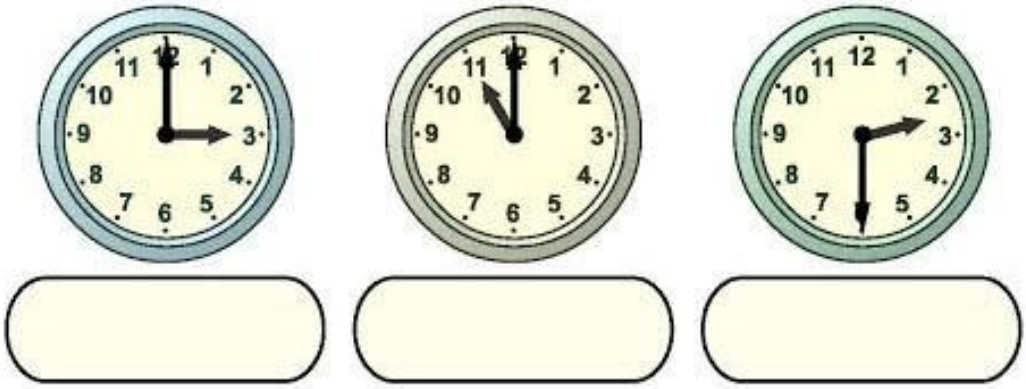

What is the the time ?

2.

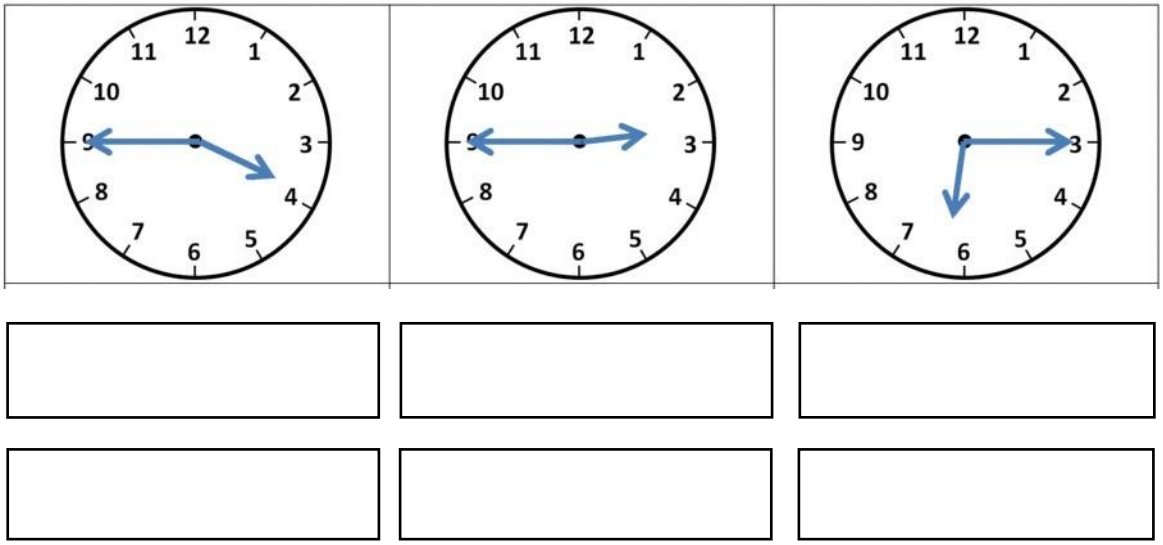

Write the time in two ways.

3.

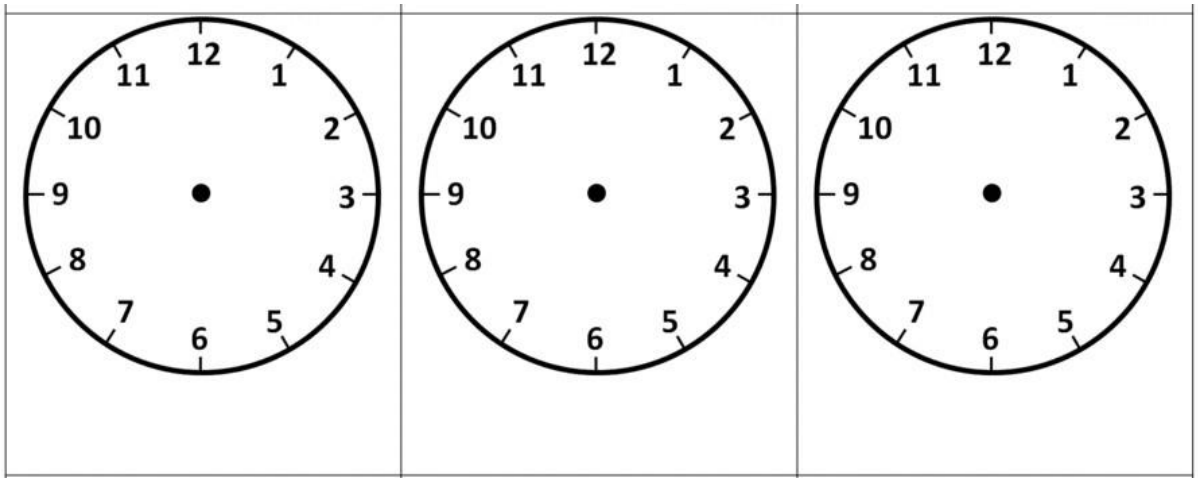

Draw hands on the clocks to show the time written below.

7:30 8:45 10:15

4. Fill in the blanks :

(i) A year has _____ months.

(ii) A week is of _____ days.

(iii) February has _____ days in a leap year.

(iv) _____,_____,_____,_____ months have 30 days.

(v) The _____ is the sixth month.

5. From the Chapter- Time. Practice in the text book the following:

(i) Exercise-8.1 (A and B)

(ii) Exercise-8.2 (A and B)

(iii) Checkpoint page no. 136