WELLAND GOULDSMITH SCHOOL
CLASS-3
MATHEMATICS
MEASUREMENT- WORKSHEET

1.

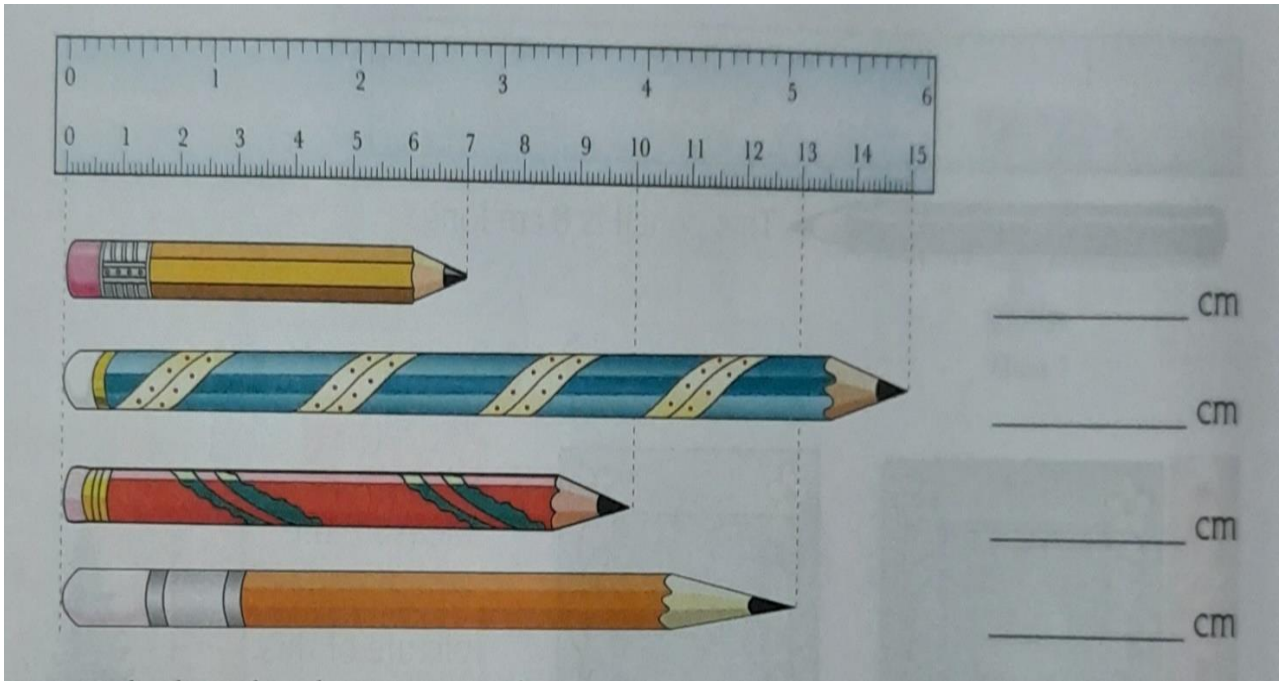

Measure the length of each pencil using the centimetre scale.

2. Put the tick mark in the correct box.

(i)

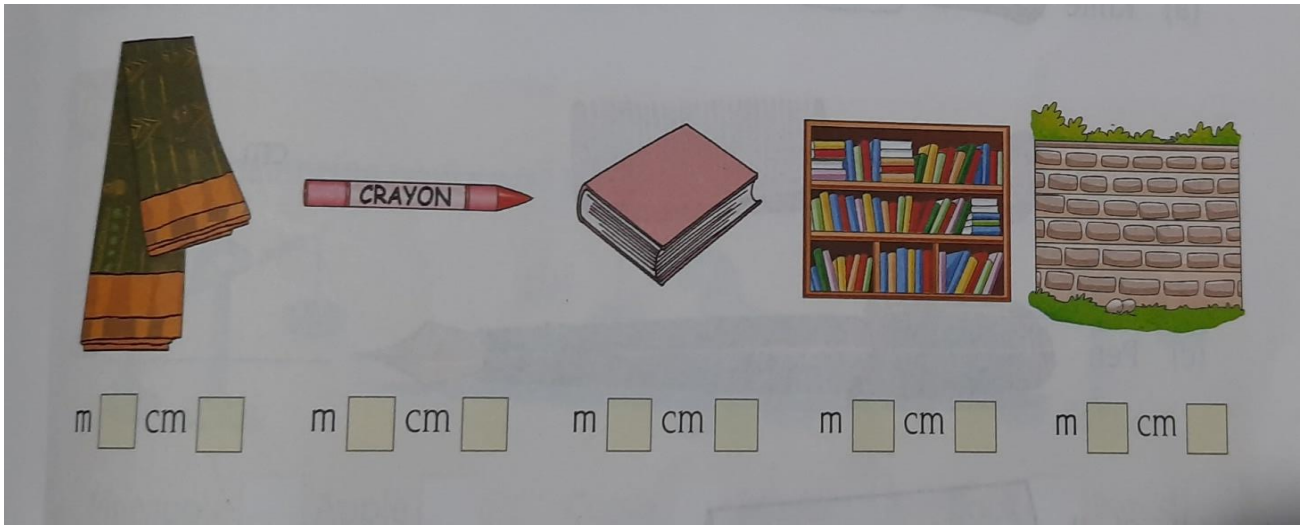

(ii)

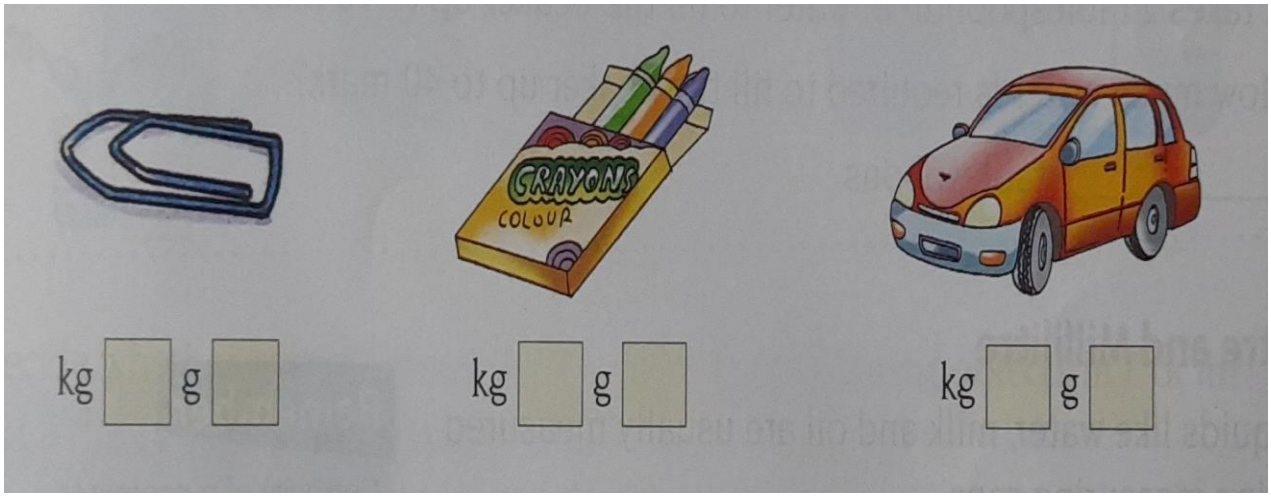

3.

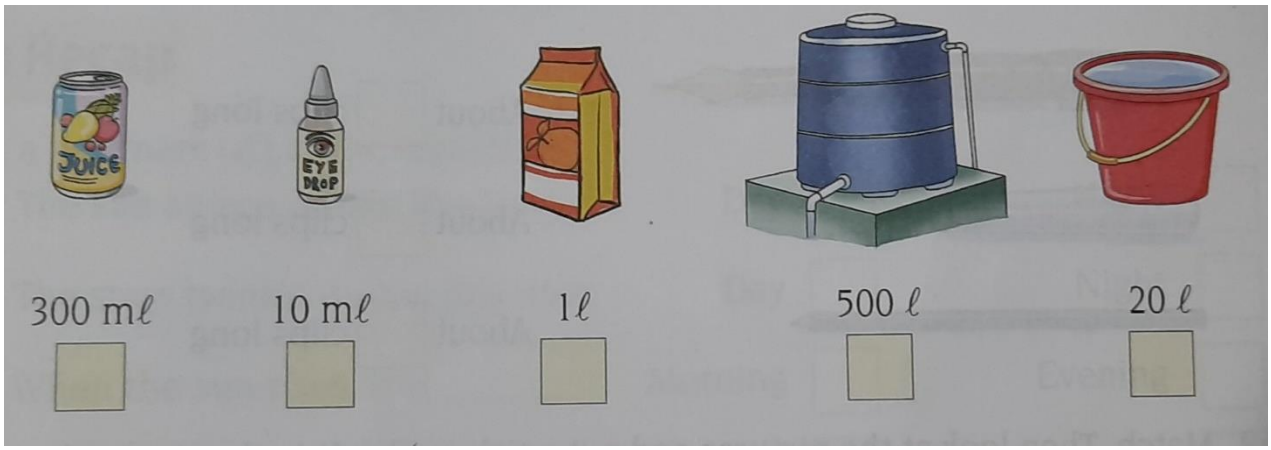

Number the objects 1 to 5, starting with the one that holds the least and ending with the one that holds the most.

4. Convert to cm.

(i) 8 m = _____ cm

(ii) 1 m 10 cm = _____ cm

5. Add the missing weights.

(i) 1 kg = 500 g + _____ g

(ii) 1 g = 200 mg + 200 mg + _____ mg + 200 mg + ____ mg